MTH 100 Name_____
Assignment 2.3

I. Melodic Intervals:
Identify the interval quantity (generic size) of the following melodic intervals.

A.
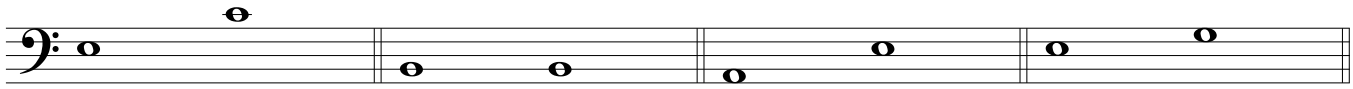
___ ___ ___ ___

B.
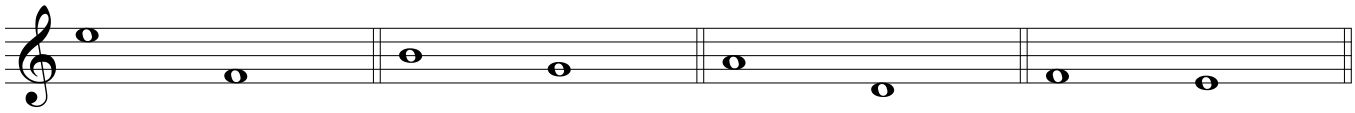
___ ___ ___ ___

C.
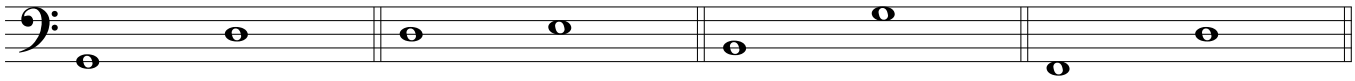
___ ___ ___ ___

D.
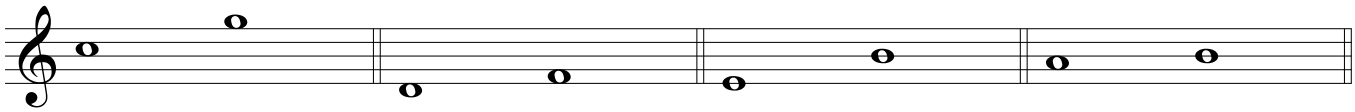
___ ___ ___ ___

II. Harmonic Intervals:
1) Complete the following harmonic intervals by writing in the pitch that is the correct interval quantity ***above*** the given pitch.
2) For 2nds, place the upper pitch slightly to the right.

A.
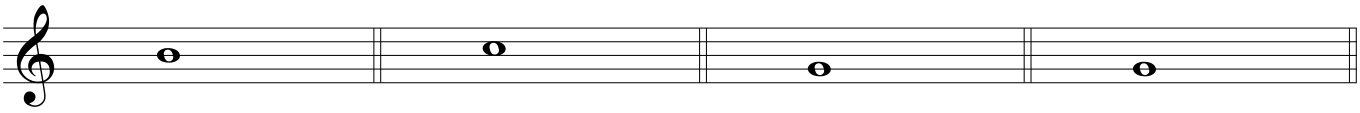
2 2 8 5

B.
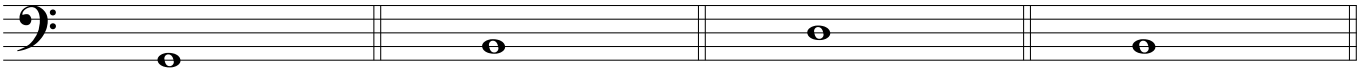
3 2 6 7

C.
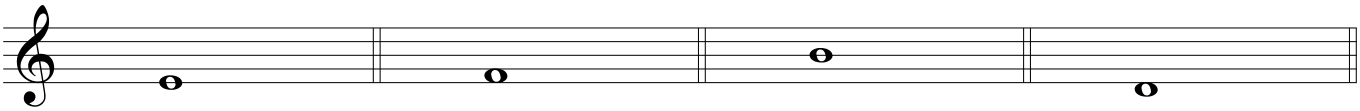
7 6 4 6

D.
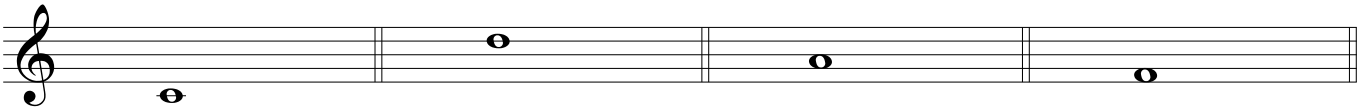
6 2 4 3

(continued on next page)

III. Harmonic Intervals:

1) Complete the following harmonic intervals by writing in the pitch that is the correct interval quantity ***below*** the given pitch.
2) For 2nds, place the lower pitch slightly to the left.

A.

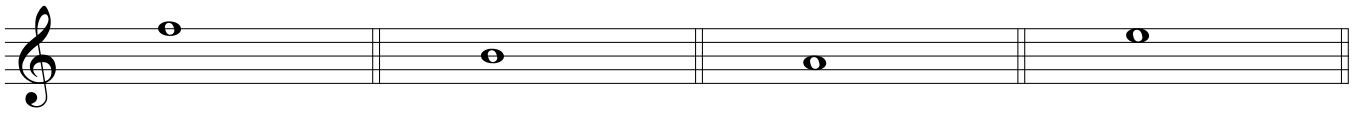

6 4 6 7

B.

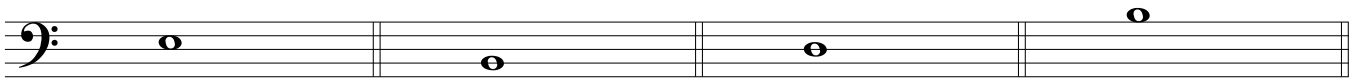

7 2 4 7

C.

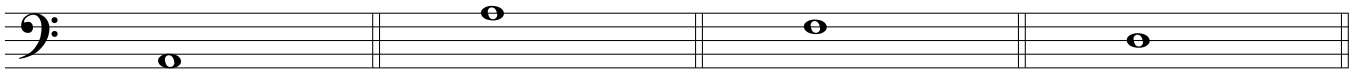

3 8 2 4

D.

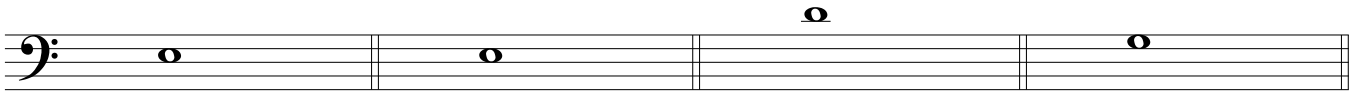

7 3 5 7

IV. Interval Quantity:

A. Identify the interval size between the pitches given in each set, <u>as though the second pitch is **above** the first</u>.

1. F–A ____ F–B ____ A–B ____ C–B ____

2. G–E ____ B–E ____ D–F ____ A–D ____

B. Identify the interval size between the pitches given in each set, <u>as though the second pitch is **below** the first</u>.

1. G–C ____ G–F ____ A–D ____ A–F ____

2. E–B ____ D–B ____ E–A ____ G–D ____