MTH 100
Assignment 1.1

Name_____

I. Pitch Identification: Identify by letter name the following pitches

A.

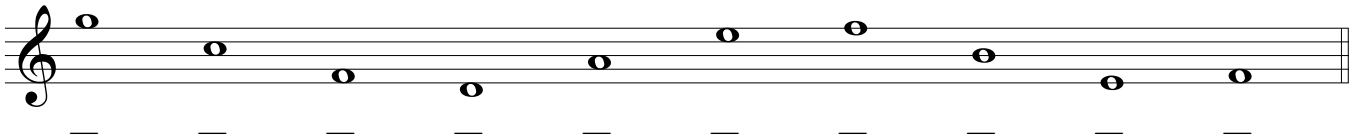

B.

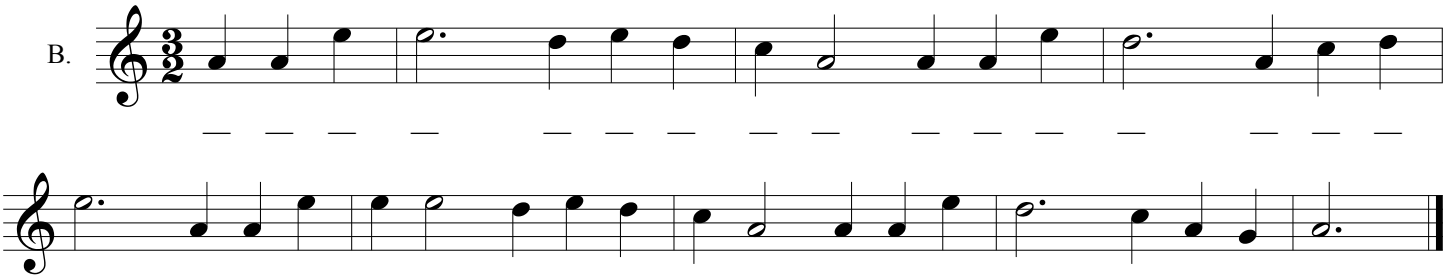

C.

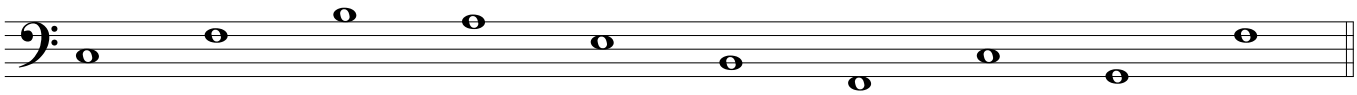

D.

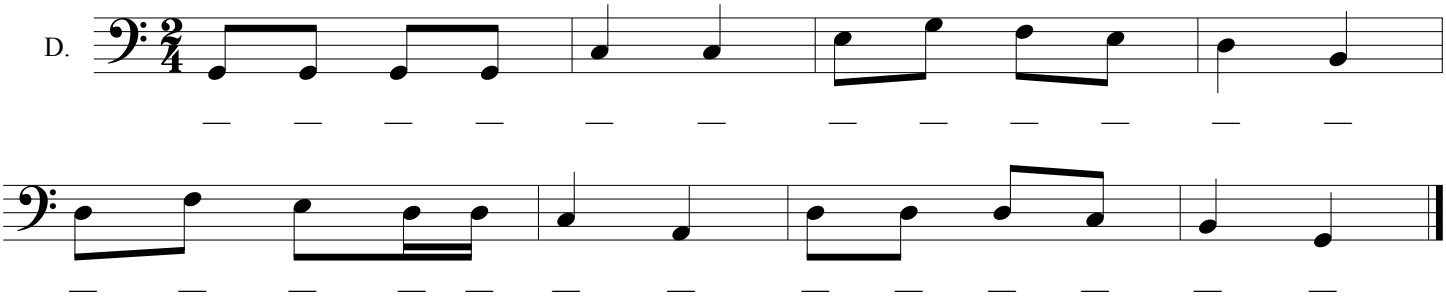

E.

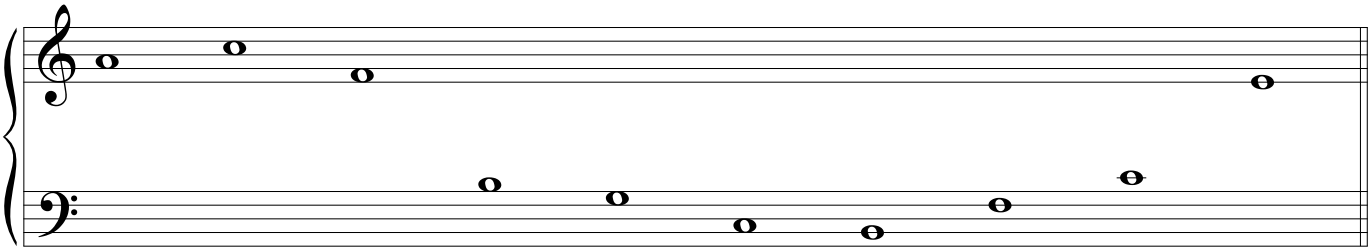

(continued on next page)

II. Keyboard Identification:

1) In the blanks below the staff, identify the pitches on the staff by letter name.
2)

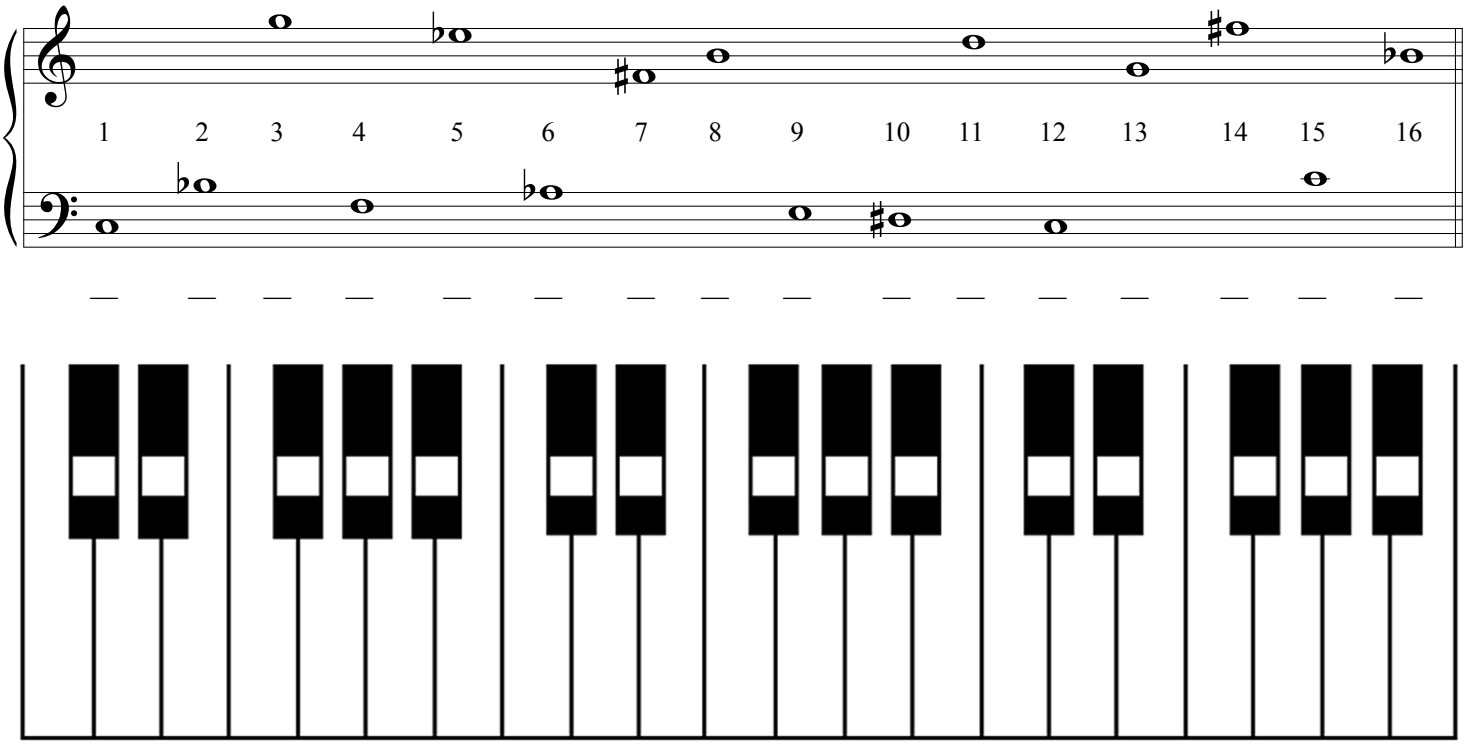

Locate each pitch on the keyboard below by placing the correct number on the appropriate white or black key.

III.

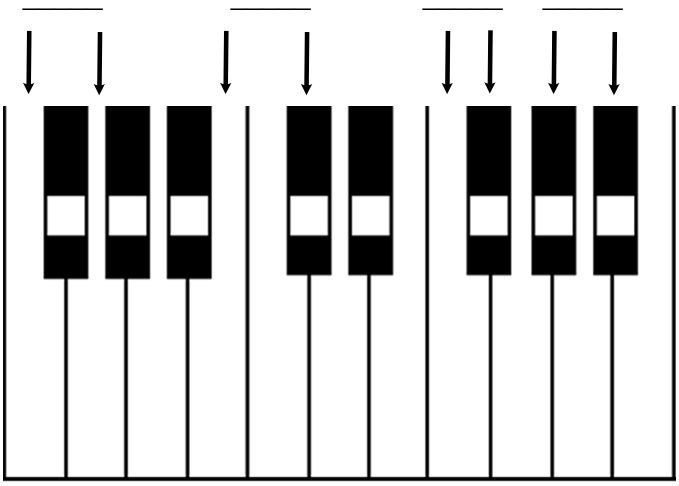

Keyboard Step Identification: Identify each pair of arrows as indicating either a whole step (**W**) or a half step (**h**)

Remember all work submitted must be your own